Maths Trail

Year 2

Write today's date: _____ _____ _____

Station 1

Find the name of the street.

Write it down.

How many letters are there? _____ letters

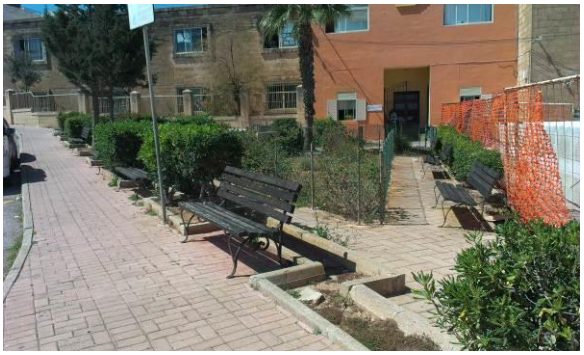

Station 2

You are here

How many benches are there in this triangular area in front of the school?

Benches

Estimate how many children sit on one bench?

Count how many children can sit on one bench?

How many children can sit on 2 benches?

Station 3

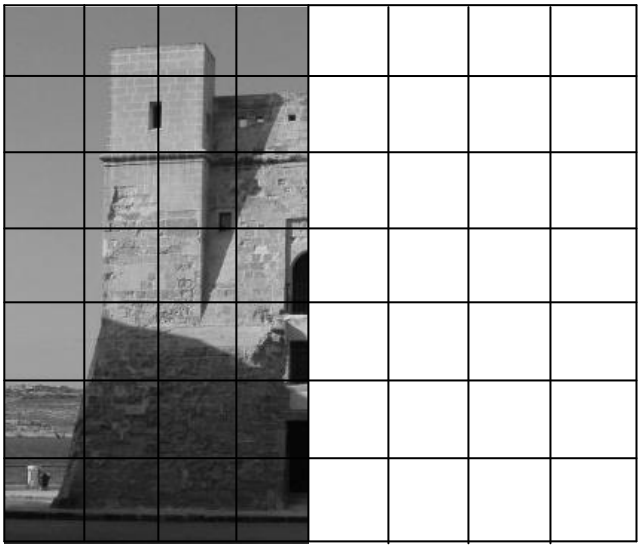

Wignacourt Tower is a very old tower.

It is symmetrical.

Draw the other half.

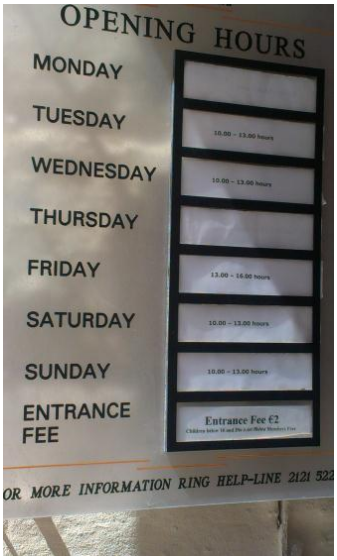

Look at the Opening Hours table.

On which days of the week is the Tower open for public?

_____

_____

_____

Station 4

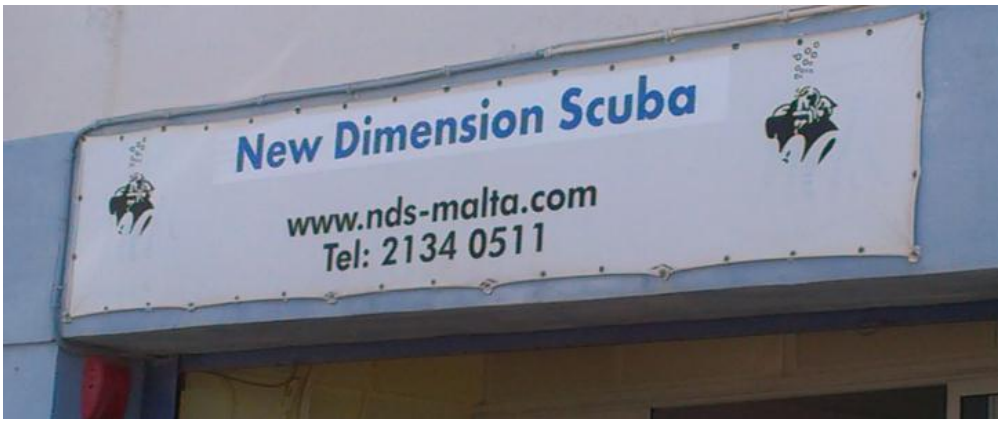

This is a Scuba Diving Service Shop.

Copy the telephone number.

___ ___ ___ ___ ___ ___ ___ ___

Use theses digits to make:

a. A two digit number. _____

b. A number between 10 and 20. _____

c. A number larger than 20. _____

d. Choose any two digits. Add them. _____

e. Choose two numbers which make 10. _____

Station 5

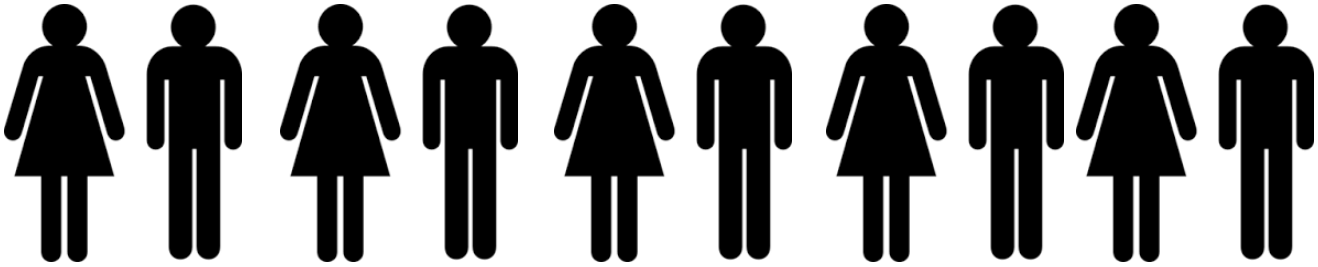

In our class there are boys and girls. Teacher puts them in a line.

Describe the pattern.

_____

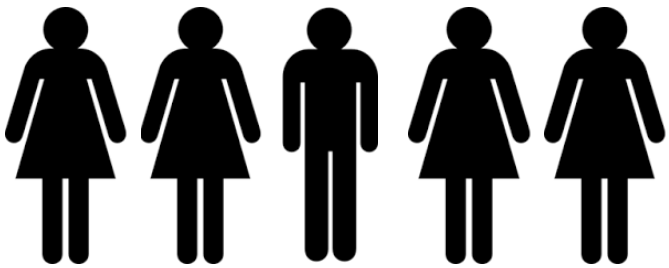

Teacher puts children in another line.

Continue this pattern.

Station 6

How many of these signs can you see on your way back.

Traffic Sign	Number
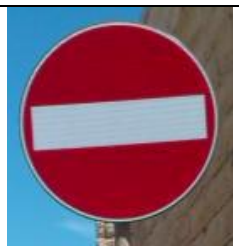	
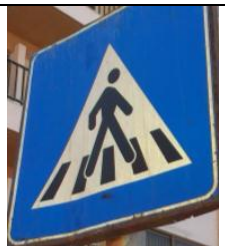	
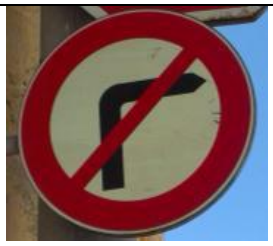	
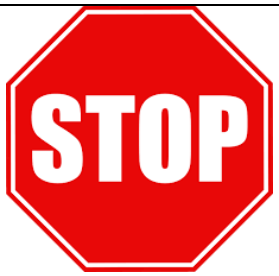	

Draw a block graph.